Chapter 7: Internal Forces

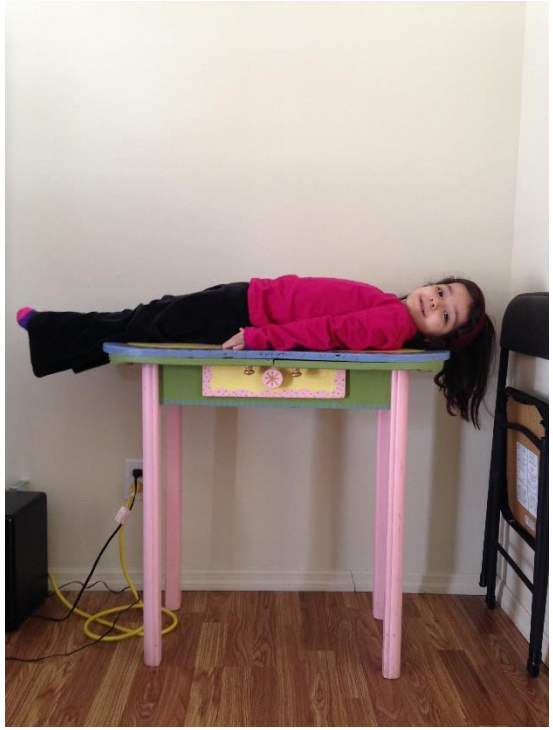

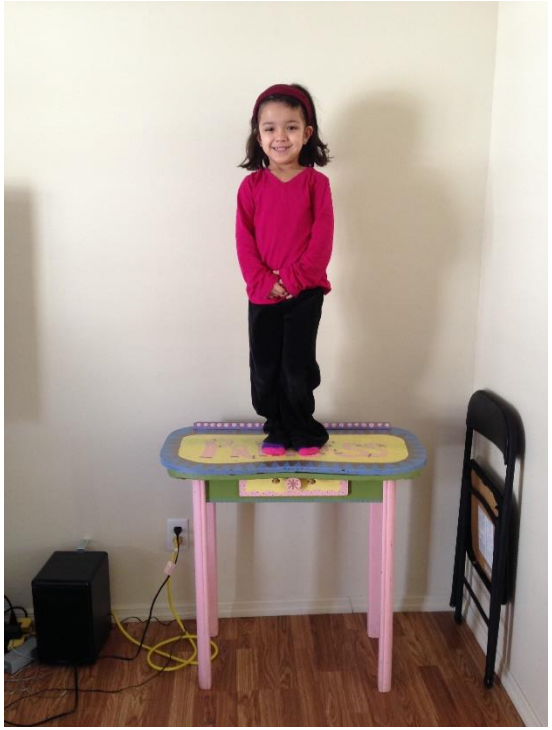

- Reaction forces in each leg approximately the same in both loading scenarios

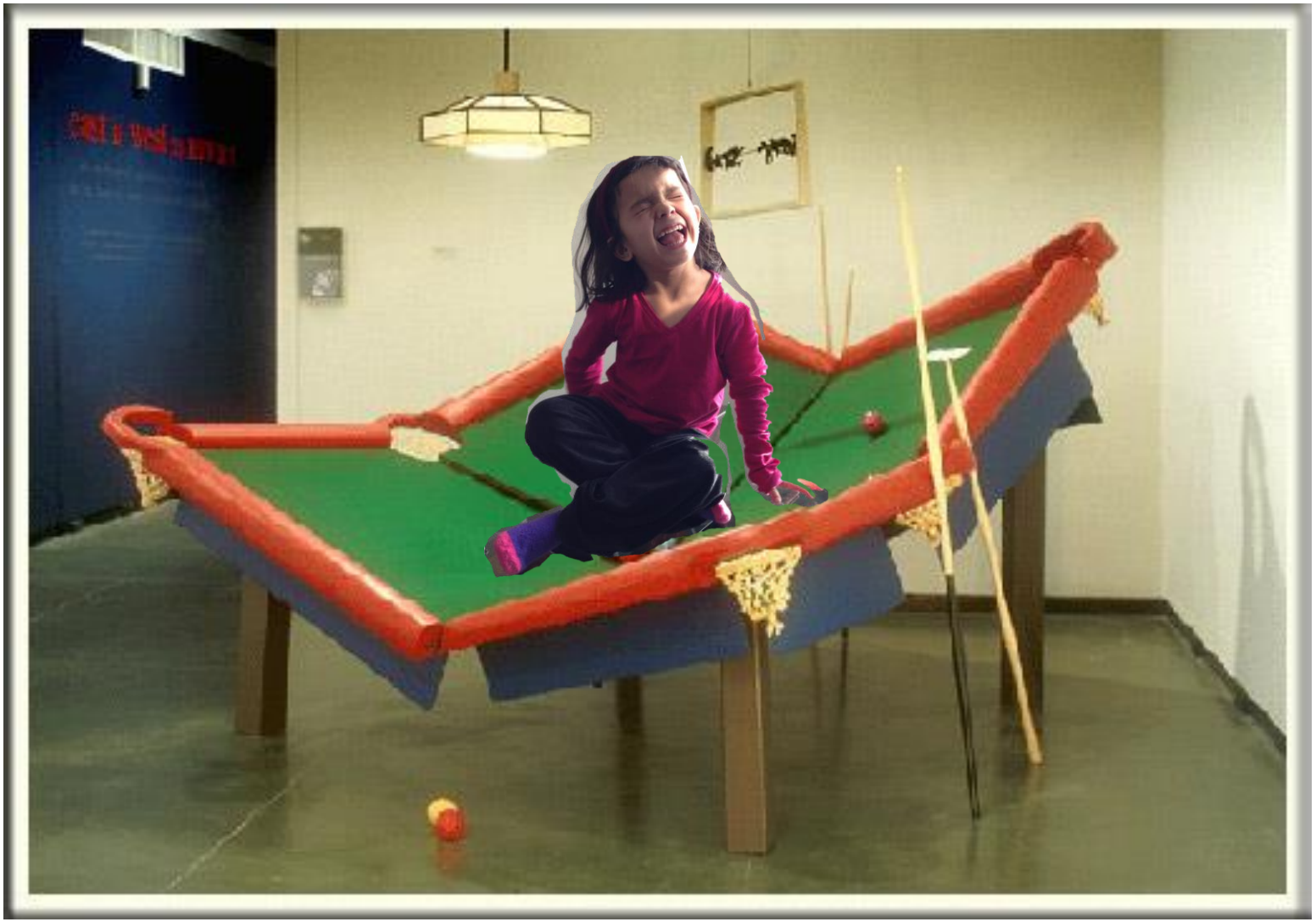

- However, each location of the table top experiences different values for the internal forces

Internal loadings developed in structural members

Structural Design: need to know the loading acting within the member in order to be sure the material can resist this loading

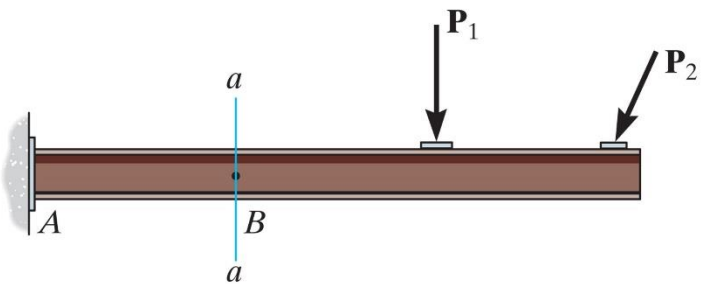

Cutting members at internal points reveal **internal forces and moments.**

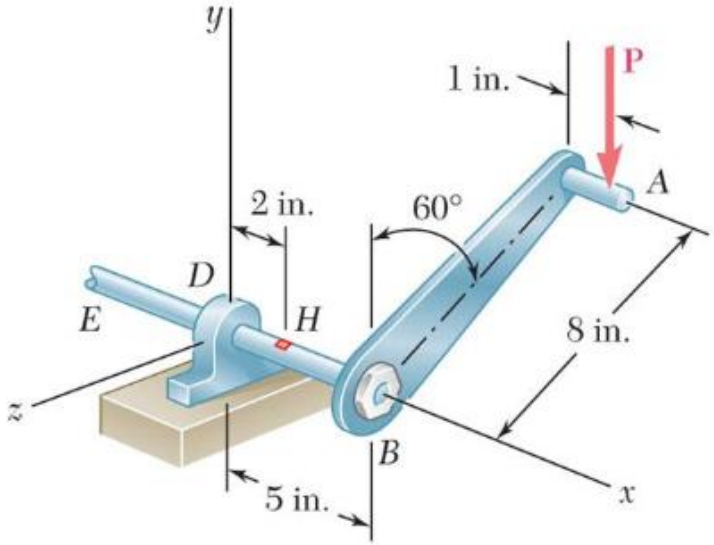
y
1 in.
P
A
2 in.
60°
D
E
H
8 in.
z
B
5 in.
x

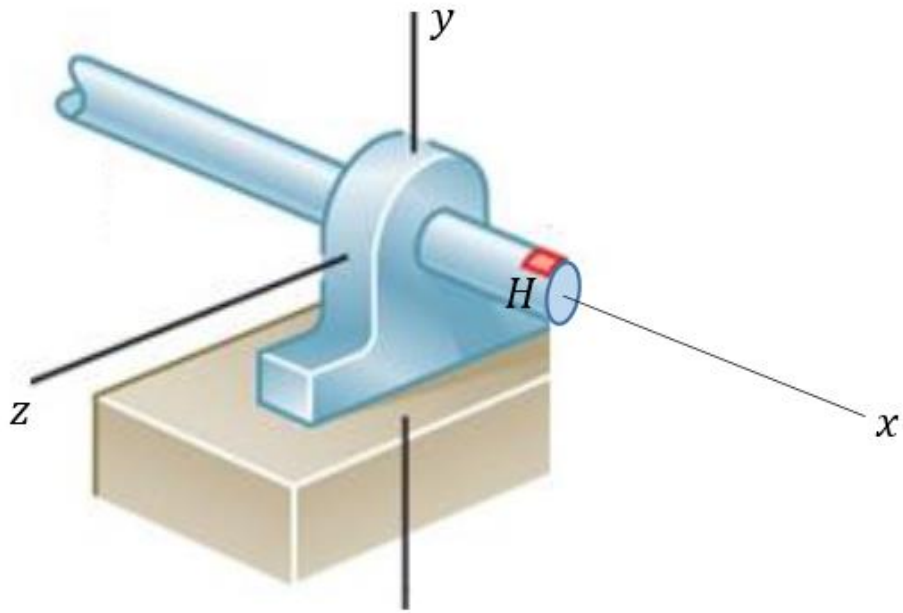
y
H
z
x

Sign conventions:

Procedure for analysis:

1. Find support reactions (free-body diagram of entire structure)
2. Pass an imaginary section through the member
3. Draw a free-body diagram of the segment that has the least number of loads on it
4. Apply the equations of equilibrium

Find the internal forces and moments at B (just to the left of P) and at C (just to the right of P)

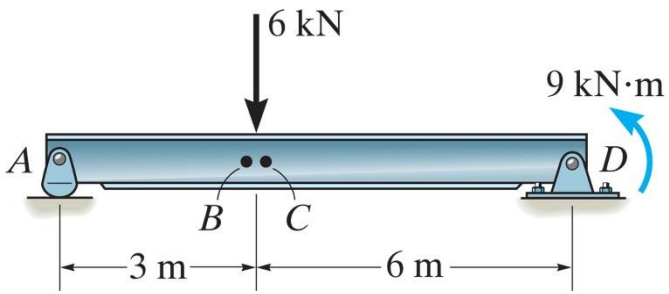

Find the internal forces and moments at C

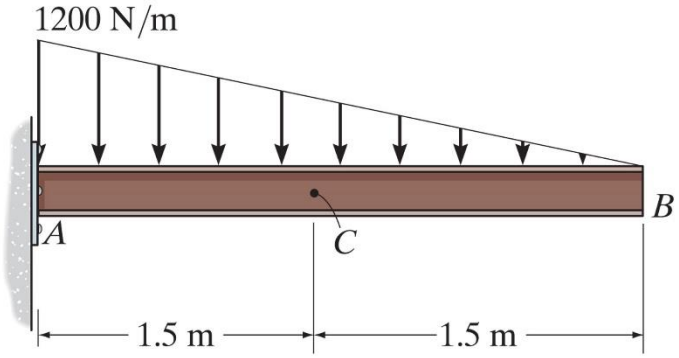

Find the internal forces and moments at D

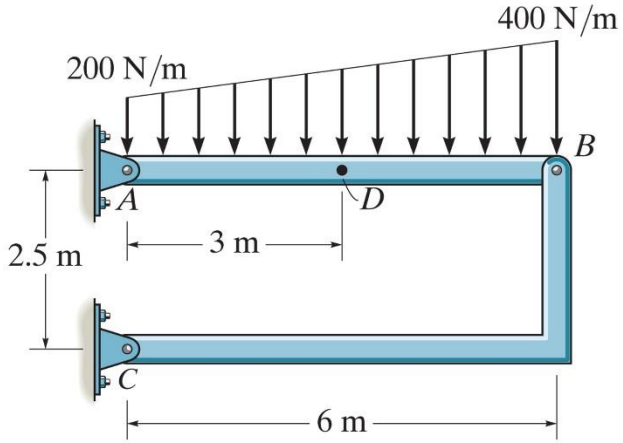

Shear and Moment Equations and Diagrams

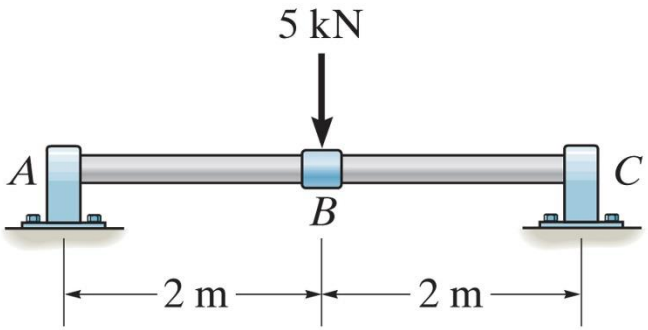

The variation in shear force $V(x)$ and bending moment $M(x)$ along a beam is often of interest. The relations for $V(x)$ and $M(x)$ are found from force and moment equilibrium, respectively

1.

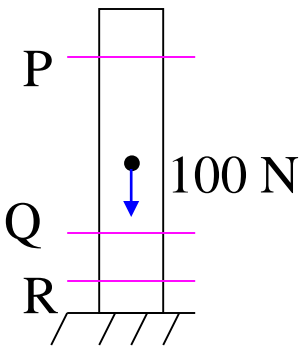

A column is loaded with a vertical 100 N force. At which sections are the internal loads the same?

A) P, Q, and R

B) P and Q

C) Q and R

D) None of the above.

2.

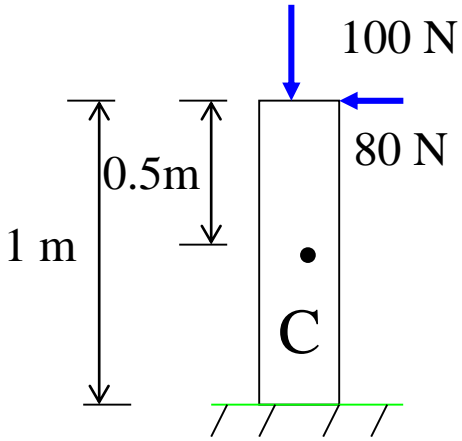

Determine the magnitude of the internal loads (normal, shear, and bending moment) at point C.

A) (100 N, 80 N, 80 N m)
B) (100 N, 80 N, 40 N m)
C) (80 N, 100 N, 40 N m)
D) (80 N, 100 N, 0 N m)

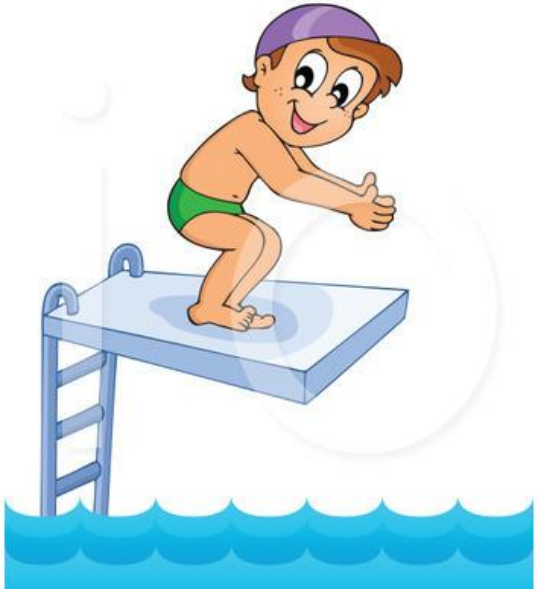

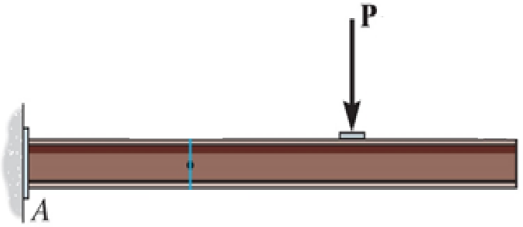
P
A

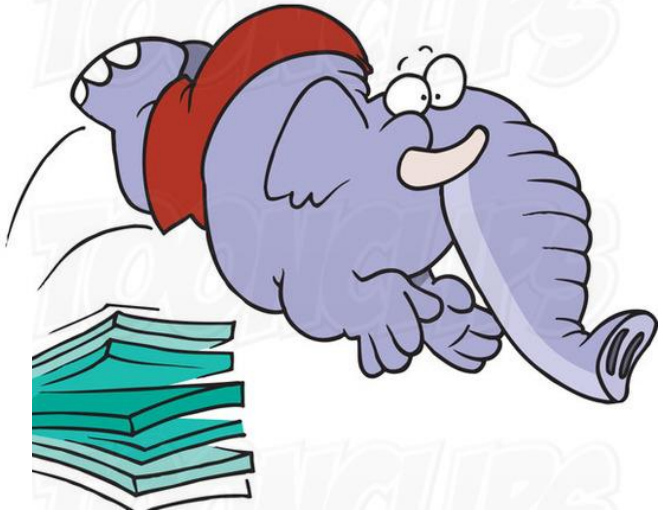

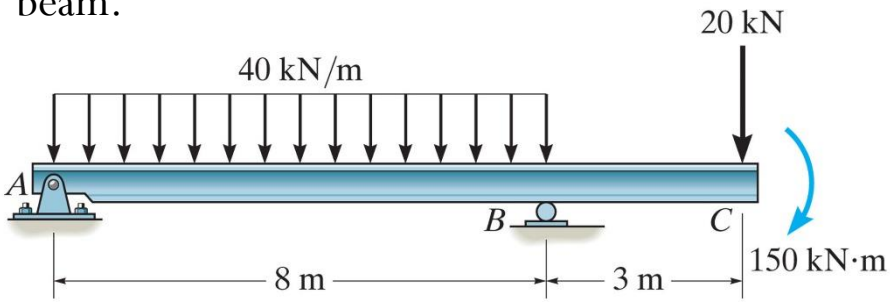

Obtain the expressions for V(x) and M(x) and draw the shear and bending moment diagram for the beam.

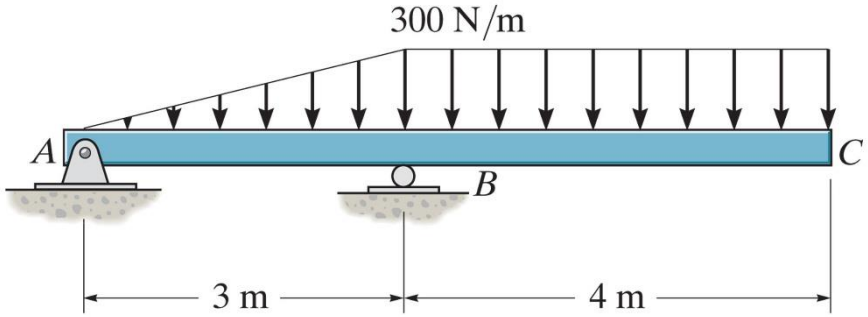

Obtain the expressions for V(x) and M(x) and draw the shear and bending moment diagram for the beam.

Relations Among Load, Shear and Bending Moments

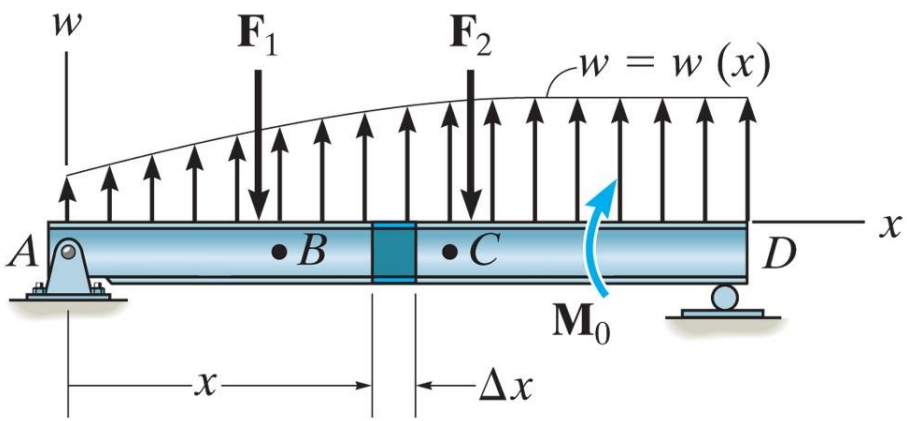

Draw the shear and bending moment diagrams for the beam and loading shown.

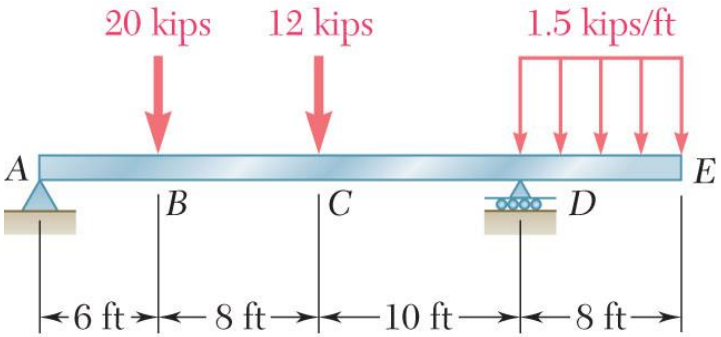

Draw the shear and bending moment diagrams for the beam and loading shown.

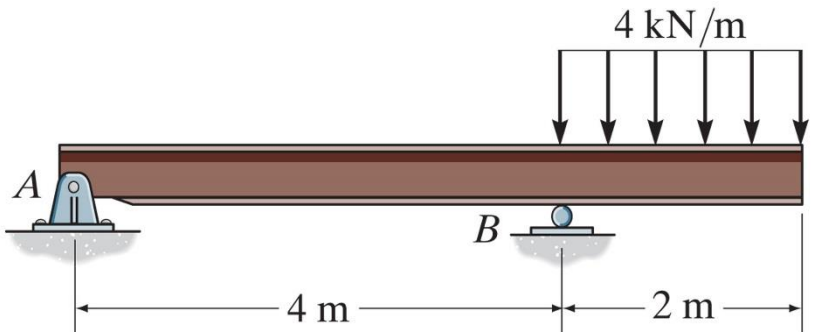

Draw the shear and bending moment diagrams for the beam and loading shown.

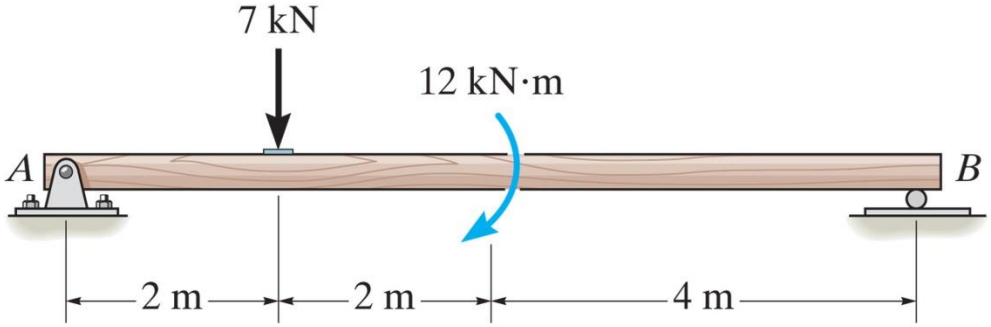

Draw the shear and bending moment diagrams for the beam and loading shown.

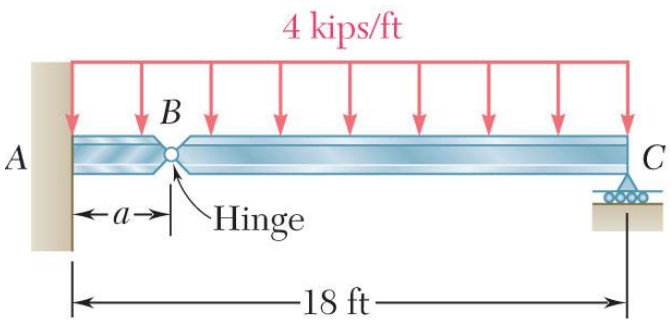

Draw the shear and bending moment diagrams for the beam and loading shown.

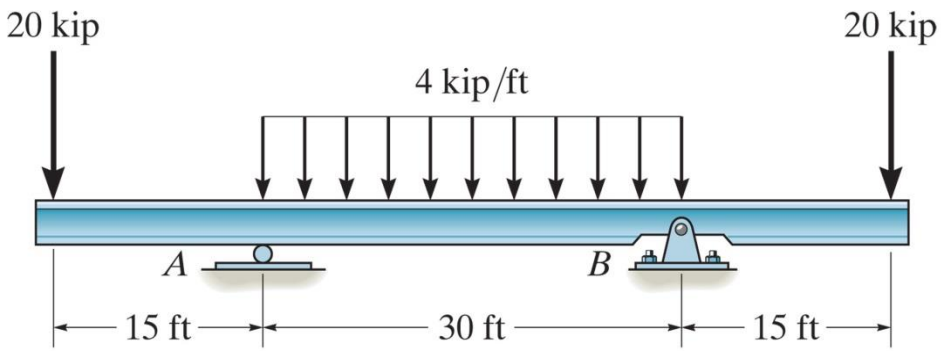

Draw the shear and bending moment diagrams for the beam and loading shown.

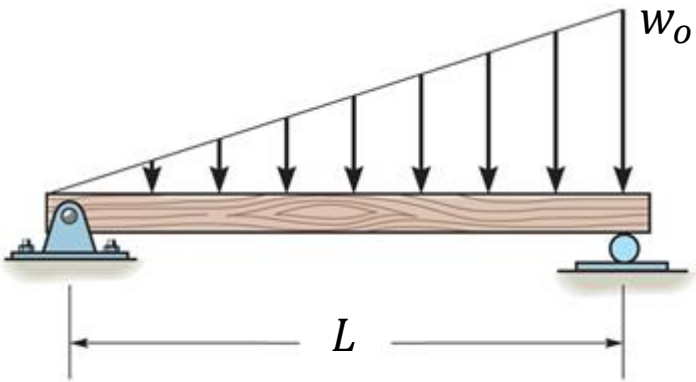

$w_o = 120$ lb/ft
$L = 12$ ft